assignment 4 Name_____

PHYS 0201

(Organic)

Note that this is not an all inclusive assignment. Anything that was covered in class is "fair game". Not everything on this assignment will necessarily be on the your test.

This assignment is to give you a feeling for how the questions on your test will be asked.

1.

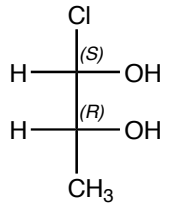

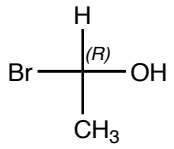

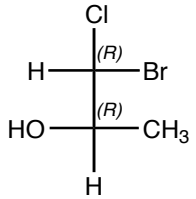

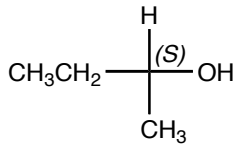

Determine the configurations (R or S) of the following chiral centers.

2. Identify whether the H_a/H_b pair of protons in the following molecules are homotopic, diastereotopic, or enantiotopic.

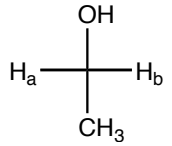

entaniotopic

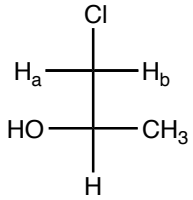

diastereotopic

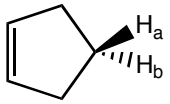

homotopic

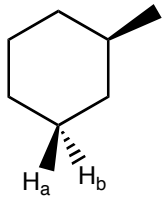

diastereotopic

3. Which of the following compounds has a meso form (the meso form, assuming it exists, is not necessarily the one that is drawn below)

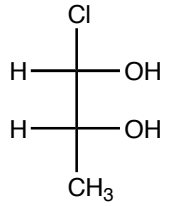

no meso form

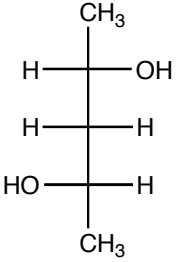

has meso complex

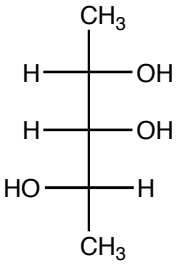

has meso complex

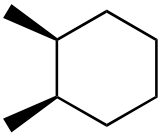

is meso complex

4. Identify whether the following reactions occur via syn addition, anti additions, or both.

a. reaction of HBr with alkenes

syn and anti

b. reaction of Br_2 with alkynes

anti

c. reaction of Na and NH_3 with alkynes

anti

d. reaction of Cl_2 with alkenes

anti

e. reaction of $Hg(O_2CCH_3)_2$ and alkenes in water

anti

f. reaction of BH_3 and alkenes

syn

5.

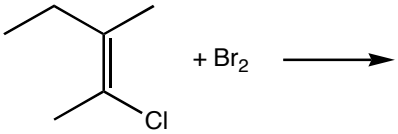

The following questions refer to the reaction below.

a. How many chiral centers are produced in the reaction.

two

b. Ignoring the stereochemistry of the addition reaction, how many stereoisomers are possible?

four

c. Considering the stereochemistry of the addition reaction, how many stereoisomers form?

two

d.

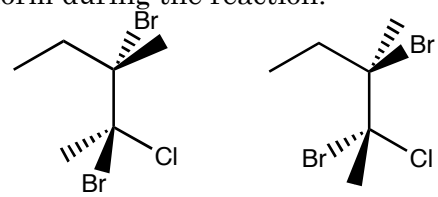

Draw the stereoisomer(s) that form during the reaction.

6.

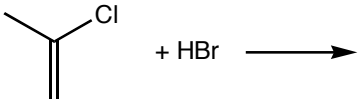

The following questions refer to the reaction below.

a. How many chiral centers are produced in the reaction.

zero

b. Ignoring the stereochemistry of the addition reaction, how many stereoisomers are possible?

one

c. Considering the stereochemistry of the addition reaction, how many stereoisomers form?

one

d.

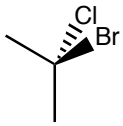

Draw the stereoisomer(s) that form during the reaction.

7. Draw a diastereomer of the following materials.

a.

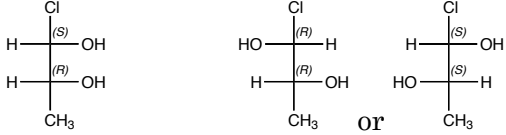

not

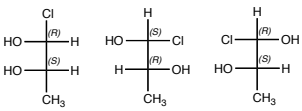

b.

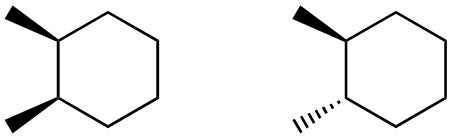

8.

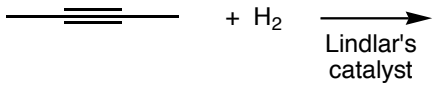

The following questions refer to the reaction below.

a. How many chiral centers are produced in the reaction?

none

b. Ignoring the stereochemistry of the addition reaction, how many stereoisomers are possible?

two (cis and trans alkenes)

c. Considering the stereochemistry of the addition reaction, how many stereoisomers form?

one

d.

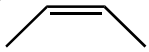

Draw the stereoisomer(s) that form during the reaction.

9. Make the following compounds using an alkyne and whatever reagents you need.

a.

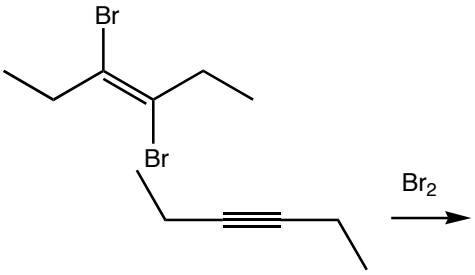

b.

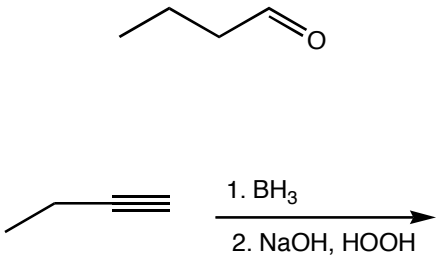

10. Starting with ethyne (only alkyne that you are allowed to use) and any other reagents, make the following compounds. (Don't forget to consider stereochemistry when appropriate.)

a.

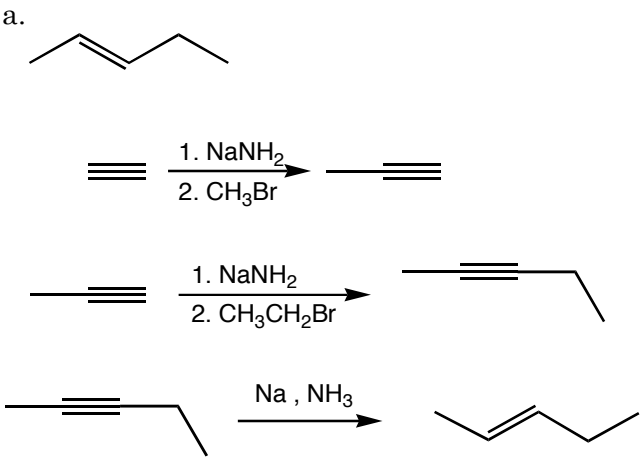

Lindlar's catalyst makes cis not trans

b.

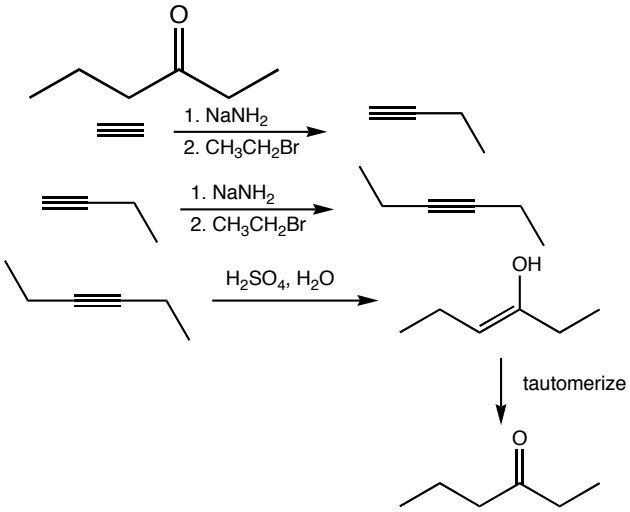